HOW MANY BLOCKS HIGH AM I?

NAME	NUMBER OF BLOCKS

HOW MANY OF THE BLOCKS IN THE LEFT COLUMN WILL BE NEEDS TO BALANCE THE BLOCK IN THE RIGHT COLUMN?

NUMBER OF BLOCKS

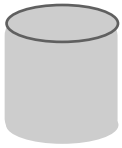		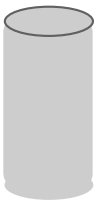
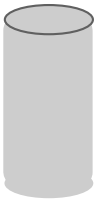		

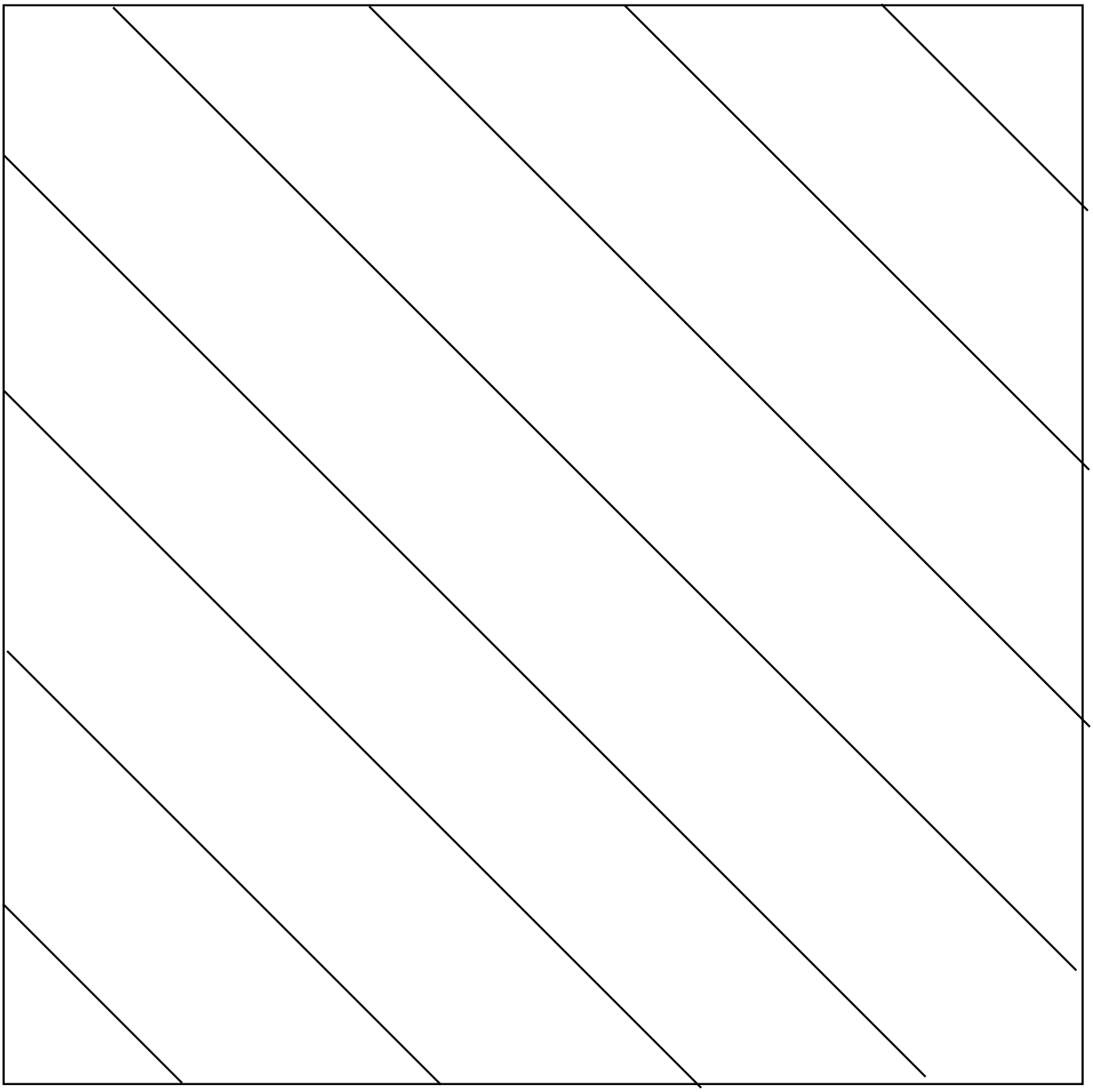

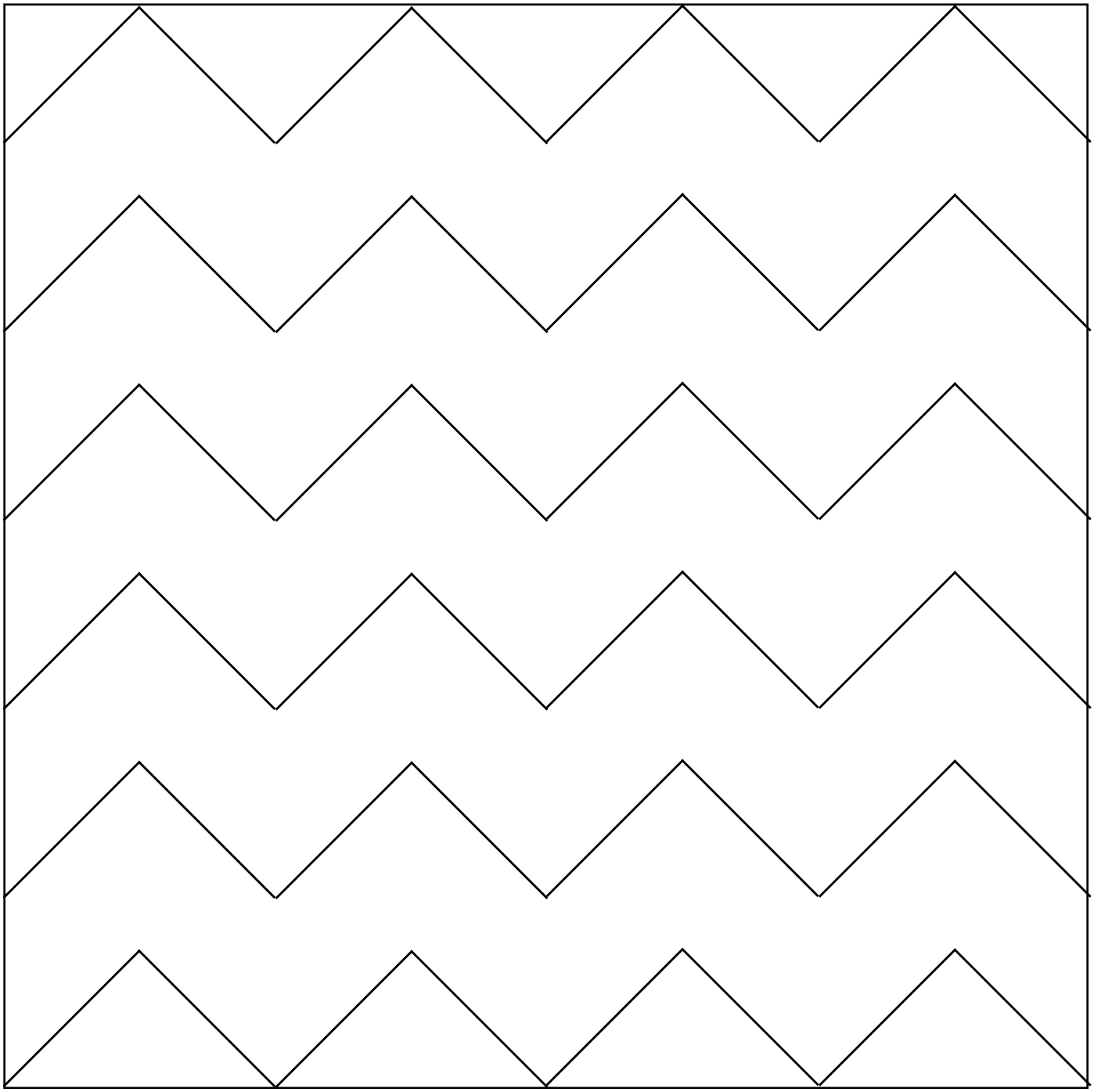

CONTINUE THE PATTERN

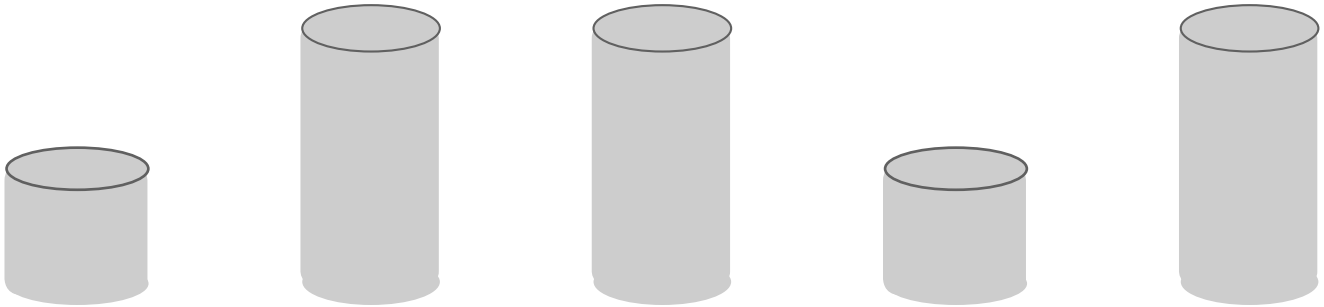

_____

_____

_____

handsonaswegrow.com